MAT 100, Quiz #8, Summer 2017 Name KEY

Instructions: Show all work. Use exact answers unless otherwise directed to round.

1.

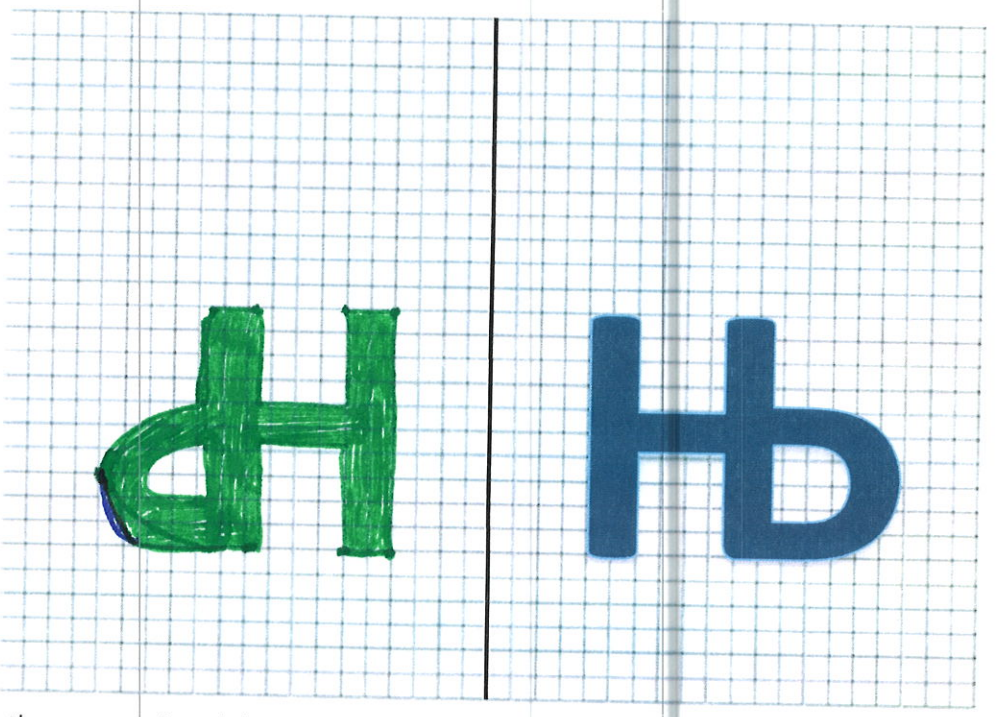

Reflect the image across the indicated line.

2.

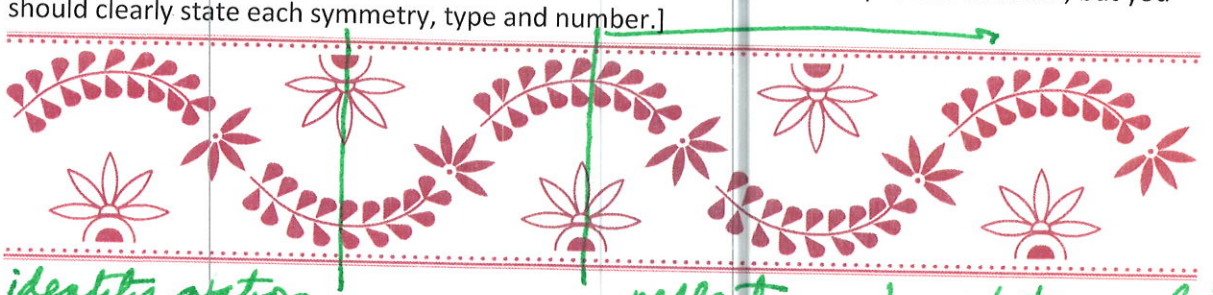

State the symmetries of the border pattern below. [You do not need to provide notation, but you should clearly state each symmetry, type and number.]

identity rotations reflections, translations, glide reflection

3. For each of the shapes below, use correct notation to indicate which type of symmetries are present.

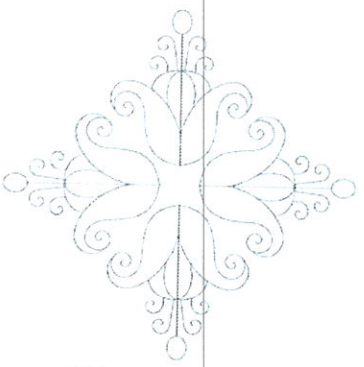

D_4

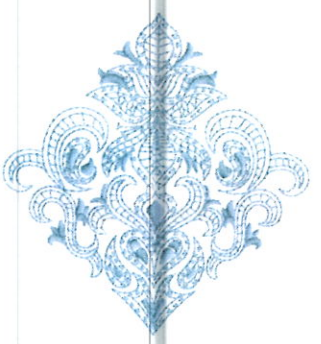

D_1