MAT-222-840 **Bank of Constructions for Exam 1** Spring 2017

Exam 1 will contain some (not all) of the following constructions. You must complete the construction using only a compass and straight edge for full credit. *These questions will be graded Full/No Credit.*

Each problem will contain the phrase: "Leave all markings and arcs, and label your points."

1.

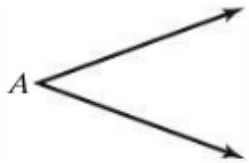

Construct an angle congruent to $\angle A$ inside the box to the right.

2.

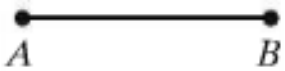

Construct the perpendicular bisector of $\overline{AB}$.

3.

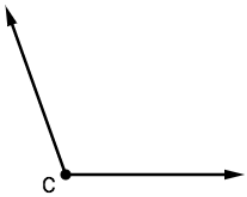

Construct the angle bisector of $\angle C$.

4.

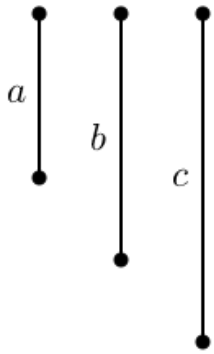

Construct a triangle with side lengths a, b, and c given below.

5.

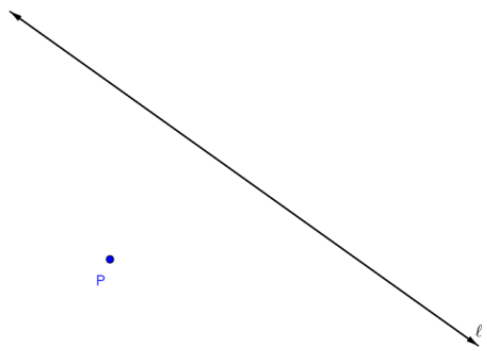

Construct a line parallel to ℓ through point P.

6.

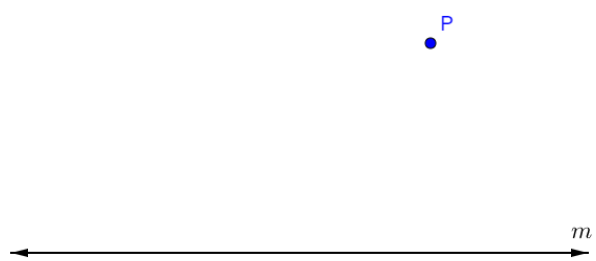

Construct a line perpendicular to ℓ through point P.